Name: Mathematics Homework 3

See if you can answer the following questions:

1.

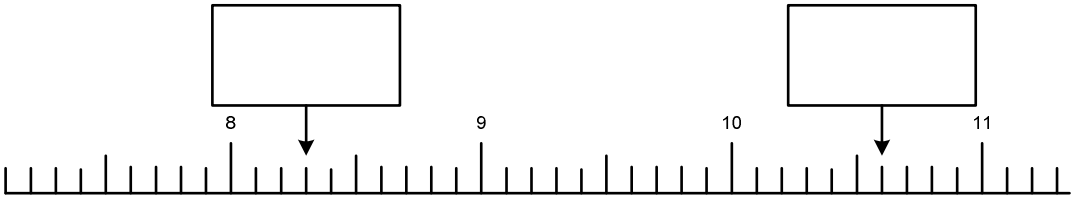

Write the numbers, as decimals, indicated by the arrows.

2.

Draw a line pairing up the numbers that add up to make 10.

| | |
|---|---|
| | 2 |
| 8 | |
| | 4.8 |
| 5 | 5 |
| | 0.76 |
| 3.7 | |
| | 7.3 |
| 5.2 | |
| | 6.3 |

3.

James states that this number is one hundred and four point fourteen. Is he correct? Why?

1004.14

4.

Calculate 12 + 9.7 + 0.6

Show your working and put your answer in the box on the right.

5.

Smallest

Largest

12 17 19 1.4

16 14

6.

Partition 34.79

7.

Molly says this number is two hundred and four point seven one. Is she correct? Why?

204.71

8.

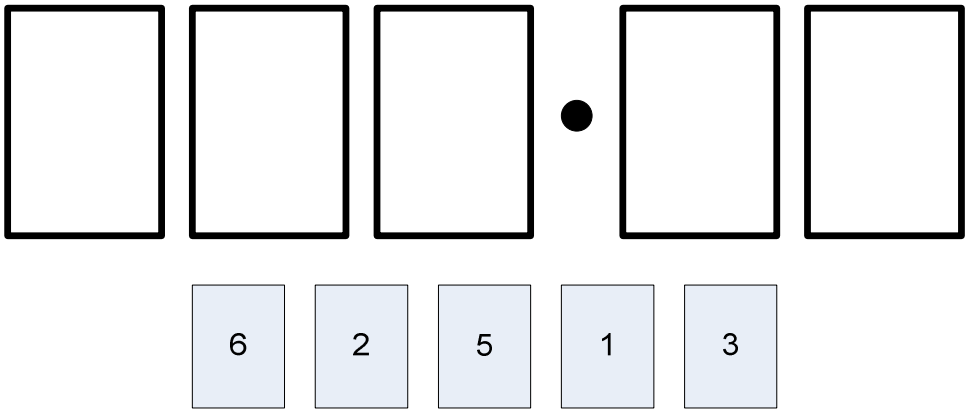

Choose which box to put each digit in to make the closest number to 100 that you can make. You must use all the digits. You can only use each digit the number of times it appears on the cards at the bottom.

9.

Lawrence went on holiday to Saudi Arabia. The flight cost him £431.78. When he got there, the hotel cost him £271.16. How much did his holiday cost?

£

Show your working and put your answer in the box on the right.

10.

Write seven hundred and twelve point four five in figures.